26.11.20

LI: To recognise note values

Instructions:

- **Work through the following slides and complete the worksheet task.**
- **Have a go at the challenge task on the final slide.**

Recognising notes

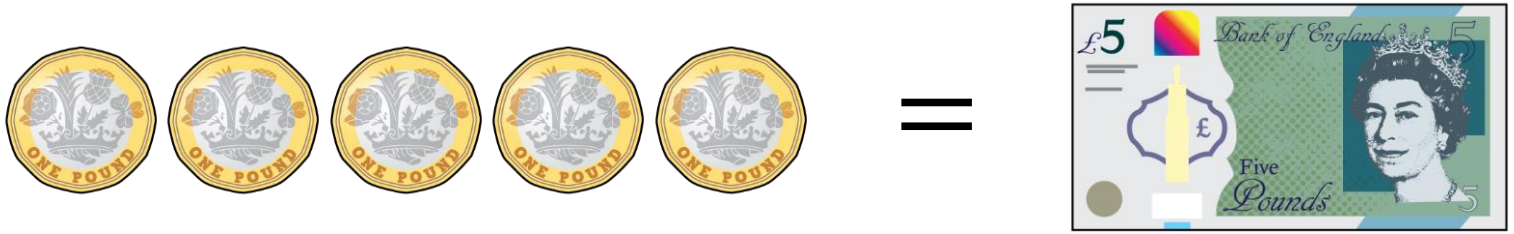

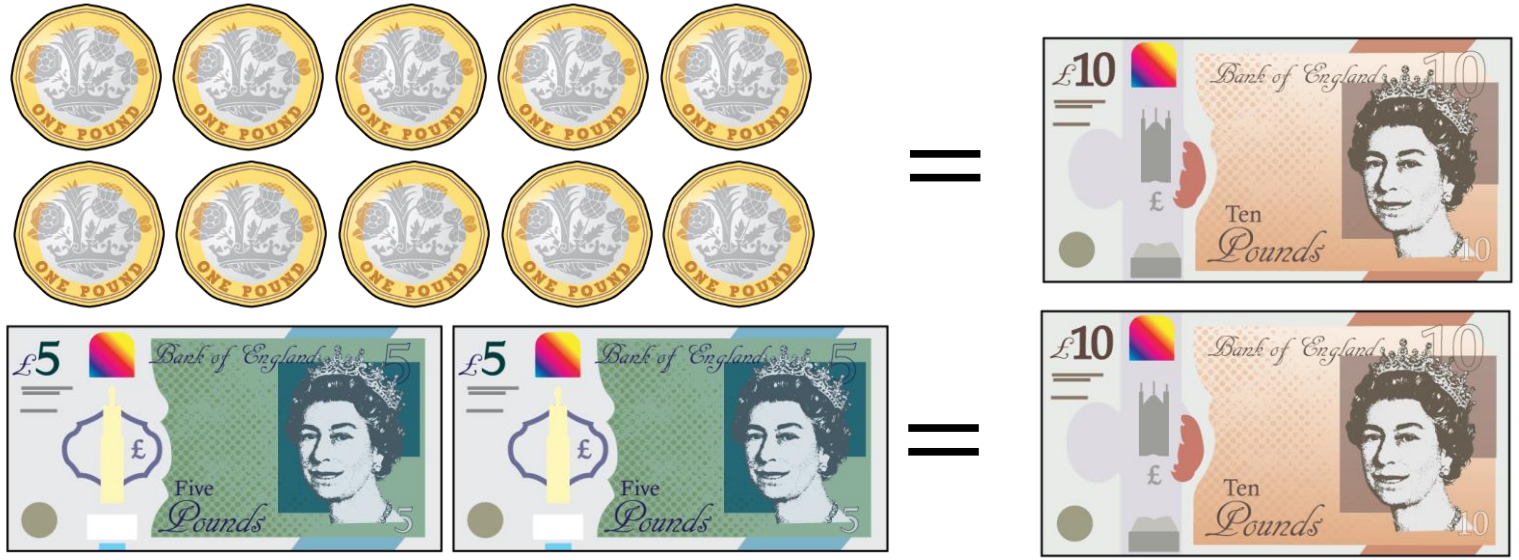

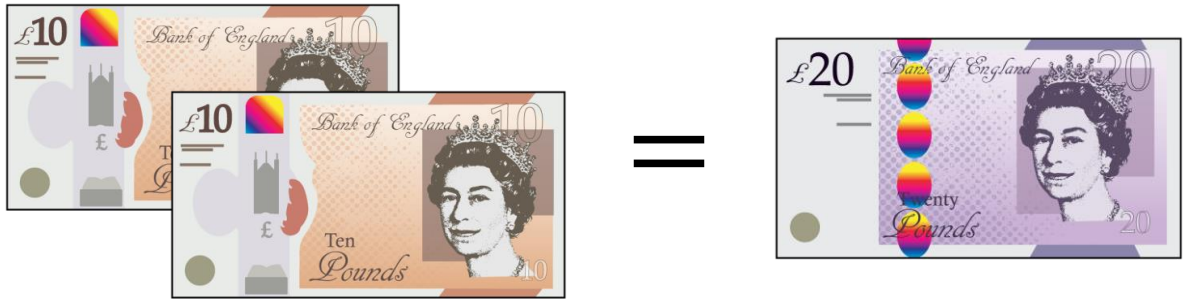
£10
Bank of England
Ten
Pounds
=
£20
Bank of England
Pounds

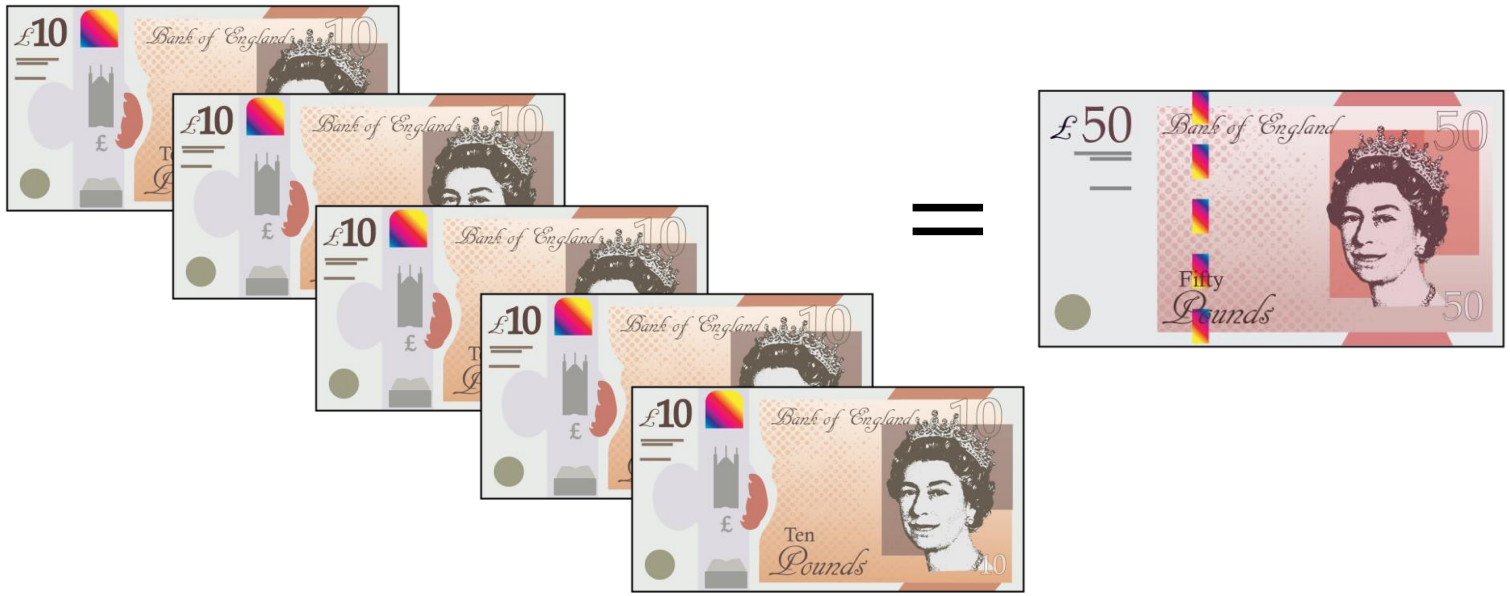
£10
Bank of England
Ten
Pounds
=
£50
Bank of England
Fifty
Pounds

From least to greatest value.

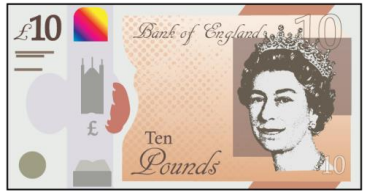

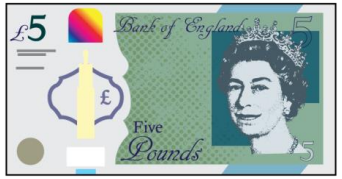

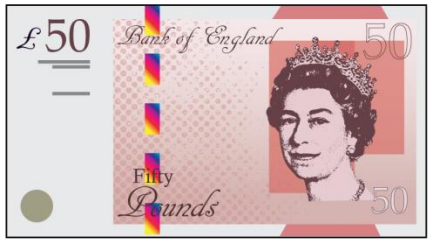

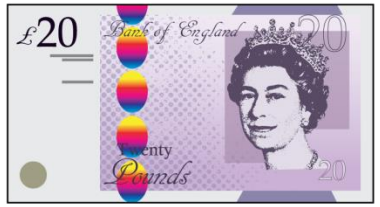

< < <

From least to greatest value.

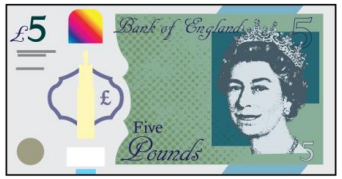

<

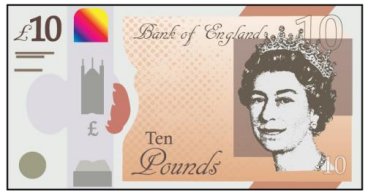

<

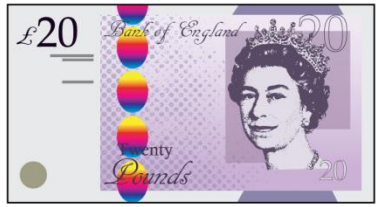

<

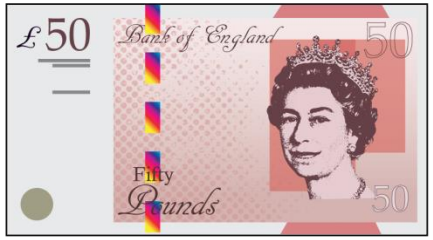

How many?

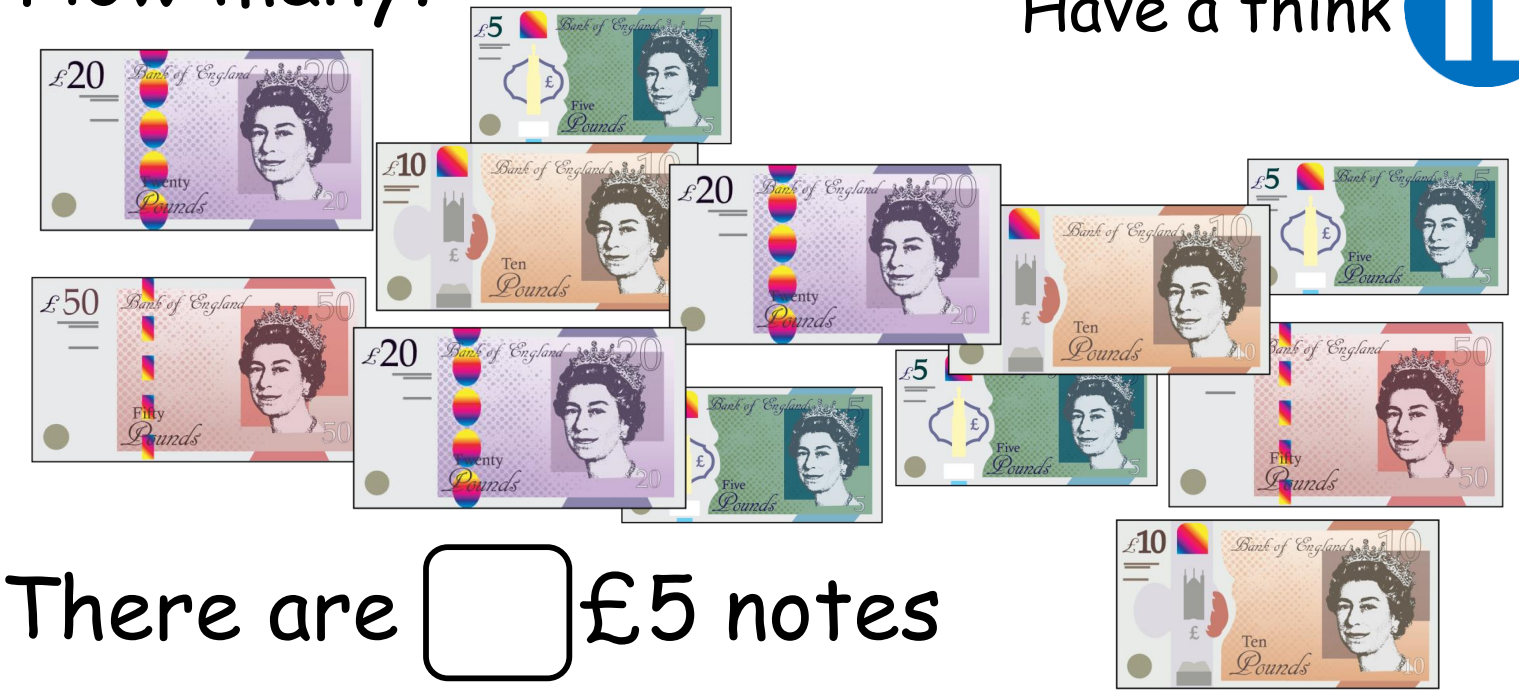

Have a think

There are ☐ £5 notes

There are ☐ £10 notes

There are ☐ £20 notes

There are ☐ £50 notes

How many?

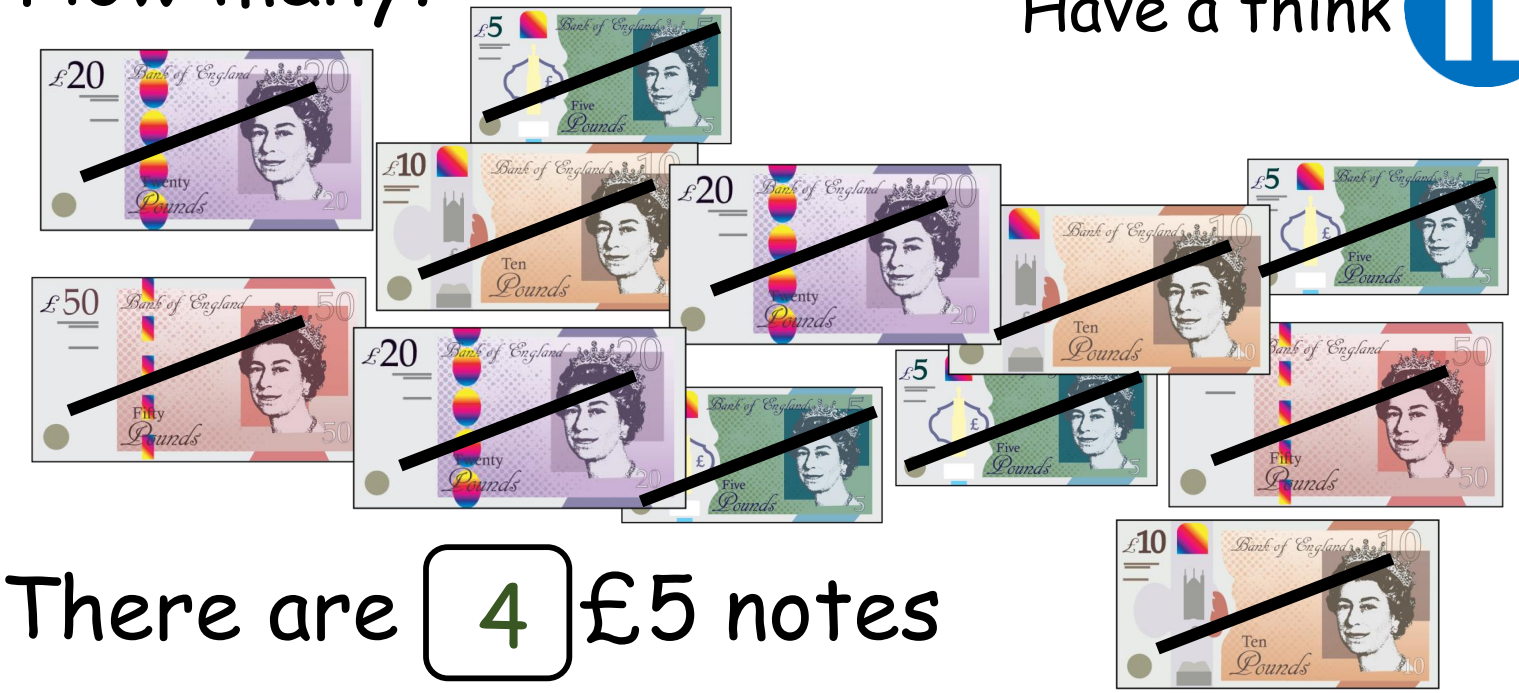

Have a think

There are 4 £5 notes

There are 3 £10 notes

There are 3 £20 notes

There are 2 £50 notes

Tasks

1. Complete today’s task sheets

2. Have a go at the challenge below

Using only notes, see how many ways you can make the following amounts:

£25
£55
£80