Recognising notes

1

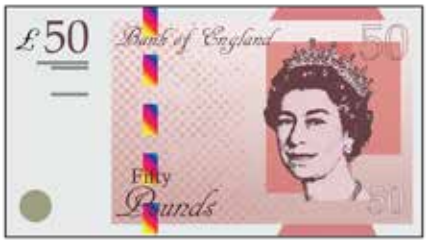

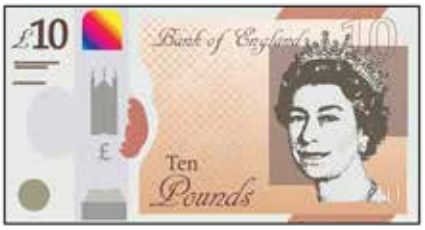

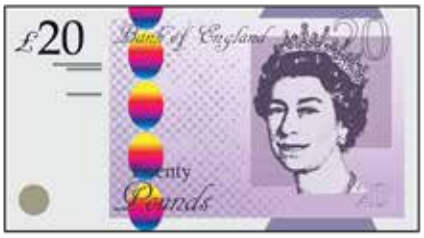

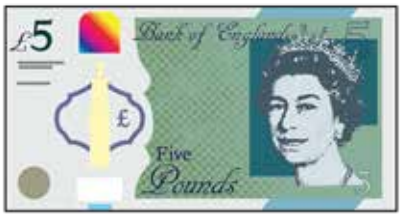

Match the note to its value.

5 pounds
20 pounds
10 pounds
50 pounds

2

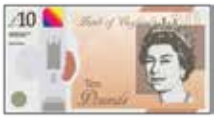

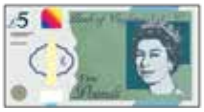

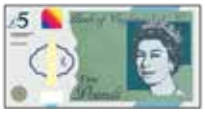

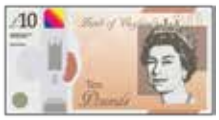

Dan has two £10 notes and one £5 note.

Circle the notes that Dan has.

3

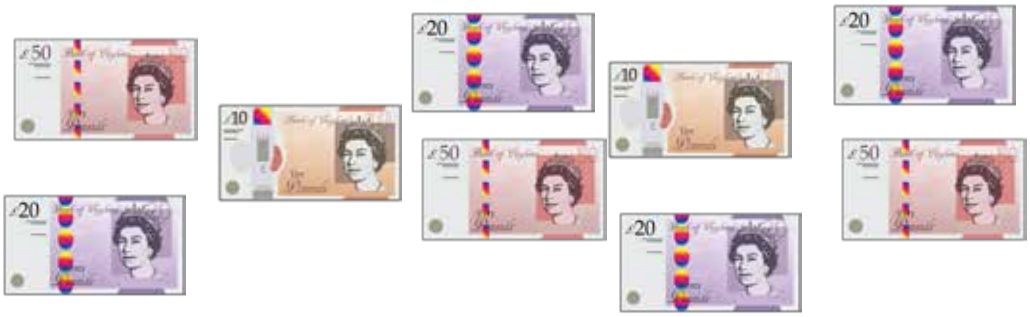

Here are some notes.

Complete the sentences.

There are ☐ £5 notes.

There are ☐ £10 notes.

There are ☐ £20 notes.

There are ☐ £50 notes.

4 Tick the note with the smaller value.

a) 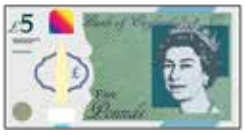 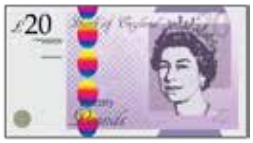

b) 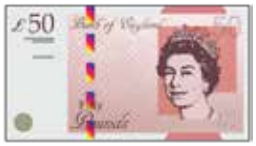 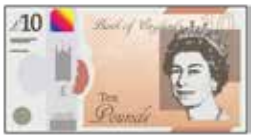

c) 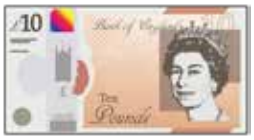 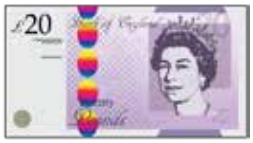

5 Write <, > or = to compare the amounts.

a) 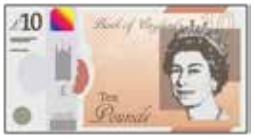 ◯ 50 pounds

b) 20 pounds ◯ 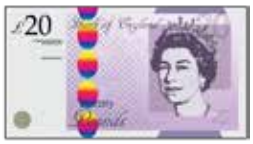

c) 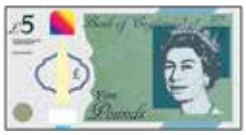 ◯ 10 pounds

6

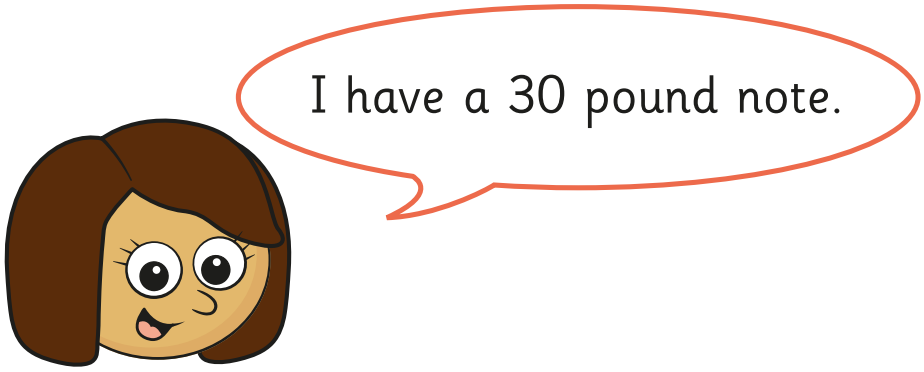

Kim has some money.

Do you agree with Kim? _____

Talk about your answer.

© White Rose Maths 2020